Question Paper Preview

Notations :

1.Options shown in green color and with ✔ icon are correct.

2.Options shown in red color and with ✖ icon are incorrect.

Question Paper Name:	Electrical Engineering 30th May 2018 Shift2
Subject Name:	Electrical Engineering
Creation Date:	2018-05-30 17:02:00
Duration:	120
Total Marks:	120
Display Marks:	No
Calculator:	None
Magnifying Glass Required?:	No
Ruler Required?:	No
Eraser Required?:	No
Scratch Pad Required?:	No
Rough Sketch/Notepad Required?:	No
Protractor Required?:	No

Display Number Panel:	Yes
Group All Questions:	No

Question Number : 1 Question Id : 5113468641 Question Type : MCQ Option Shuffling : Yes Display Question Number : Yes Single Line Question Option : No Option Orientation : Vertical

If $A = \begin{bmatrix} 2 & 0 & 6 \\ 4 & 5 & 0 \\ 1 & 5 & k \end{bmatrix}$ is a singular matrix then the value of k =

Options :

1. ✖ 5

2. ✖ -7

3. ✔ -9

4. ✖ 10

Question Number : 2 Question Id : 5113468642 Question Type : MCQ Option Shuffling : Yes Display Question Number : Yes Single Line Question Option : No Option Orientation : Vertical

If $A = \begin{bmatrix} -1 & 2 & -2 \\ 1 & 2 & 1 \\ -1 & -1 & 0 \end{bmatrix}$ then the characteristic polynomial of A is

Options :

1. ✔ $\lambda^3 - \lambda^2 - 5\lambda + 5$

2. ✖ $\lambda^3 - \lambda^2 + 5\lambda + 5$

3. ✖ $\lambda^3 + \lambda^2 - 5\lambda - 5$

4. ✖ $\lambda^3 - \lambda^2 + 5\lambda + 5$

Question Number : 3 Question Id : 5113468643 Question Type : MCQ Option Shuffling : Yes Display Question Number : Yes Single Line Question Option : No Option Orientation : Vertical

If $I = \int_0^{\frac{\pi}{2}} \frac{\sqrt{\sin x}}{\sqrt{\sin x} + \sqrt{\cos x}}\, dx$ then the value of I is

Options :

1. ✖ $\frac{\pi}{8}$

2. ✖ $\frac{\pi}{6}$

3. ✖ $\frac{\pi}{5}$

4. ✔ $\frac{\pi}{4}$

Question Number : 4 Question Id : 5113468644 Question Type : MCQ Option Shuffling : Yes Display Question Number : Yes Single Line Question Option : No Option Orientation : Vertical

If $f(x) = x^2 - 6x + 8$ satisfies all the conditions of Rolle's mean value theorem [2, 4], then 'c' of the mean value theorem

Options :

1. ✖ 6

2. ✔ 3

3. ✖ 4

4. ✖ 5

Question Number : 5 Question Id : 5113468645 Question Type : MCQ Option Shuffling : Yes Display Question Number : Yes Single Line Question Option : No Option Orientation : Vertical

The unit vector normal to $x^2 - y^2 + z = 2$ at the point $(1, -1, 2)$ is

Options :

1. ✔ $\frac{2i+2j+z}{3}$

2. ✖ $\frac{2i+2j-z}{3}$

3. ✖ $\frac{2i+j+z}{3}$

4. ✖ $\frac{i+2j+z}{3}$

Question Number : 6 Question Id : 5113468646 Question Type : MCQ Option Shuffling : Yes Display Question Number : Yes Single Line Question Option : No Option Orientation : Vertical

If $\phi = xyz$ the directional derivative of ϕ in the direction of i is

Options :

1. ✖ 0(zero)

2. ✔ 1

3. ✖ 2

4. ✖ -1

Question Number : 7 Question Id : 5113468647 Question Type : MCQ Option Shuffling : Yes Display Question Number : Yes Single Line Question Option : No Option Orientation : Vertical

The solution of $x\,dy - y\,dx = \lambda\,(x^2+y^2)\,dy$ is

Options :

1. ✔ $tan^{-1}\frac{y}{x} = \lambda\, y + c$

2. ✖ $tan^{-1}\frac{x}{y} = \lambda\, x + c$

3. ✖ $sin^{-1}\frac{y}{x} = \lambda y + c$

4. ✖ $cos^{-1}\frac{y}{x} = \lambda y + c$

Question Number : 8 Question Id : 5113468648 Question Type : MCQ Option Shuffling : Yes Display Question Number : Yes Single Line Question Option : No Option Orientation : Vertical

The Particular integral of $(D^3 - 4D^2)y = 8$ is

Options :

1. ✖ x^2

2. ✔ $-x^2$

3. ✖ x^{-2}

4. ✖ x^3

Question Number : 9 Question Id : 5113468649 Question Type : MCQ Option Shuffling : Yes Display Question Number : Yes Single Line Question Option : No Option Orientation : Vertical

If L[f(t)] denotes the Laplace transform of f(t) ,then L[t sin2t] =

Options :

1. ✔ $\frac{4}{(s^2+4)^2}$

2. ✖ $\frac{4s}{(s^2-4)^2}$

3. ✖ $\frac{4s}{(s^2+4s)^2}$

4. ✖ $\frac{4s}{(s^2+4)^2}$

Question Number : 10 Question Id : 5113468650 Question Type : MCQ Option Shuffling : Yes Display Question Number : Yes Single Line Question Option : No Option Orientation : Vertical

If C is a circle given by |z|= 2 and f(z) = $\frac{z-2}{z(z-1)}$ then the value of Res $[f(z)]_{z=1}$

Options :

1. ✖ 2

2. ✖ -2

3. ✖ 1

4. ✔ -1

Display Number Panel: Yes
Group All Questions: No

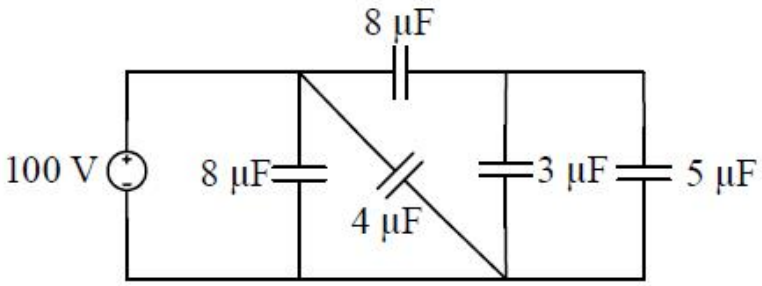

Question Number : 11 Question Id : 5113468651 Question Type : MCQ Option Shuffling : Yes Display Question Number : Yes Single Line Question Option : No Option Orientation : Vertical

Find the charging time to charge the capacitances shown in below figure, by steady direct current of constant magnitude of 10 A.

Options :

1. ✖ 100 μS

2. ✖ 28 μS

3. ✔ 160 μS

4. ✖ 280 μS

Question Number : 12 Question Id : 5113468652 Question Type : MCQ Option Shuffling : Yes Display Question Number : Yes Single Line Question Option : No Option Orientation : Vertical

What is the energy supplied by the unit impulse source, when it is applied to an inductor of value 1H

Options :

1. ✖ ∞

2. ✖ 1 J

3. ✔ 0.5 J

4. ✖ 0 J

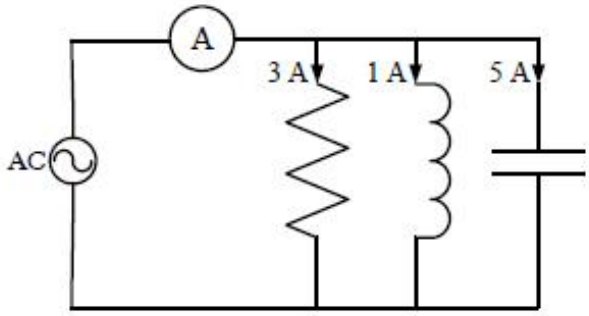

Question Number : 13 Question Id : 5113468653 Question Type : MCQ Option Shuffling : Yes Display Question Number : Yes Single Line Question Option : No Option Orientation : Vertical

The current read by the ammeter A in the circuit shown in the figure is

Options :

1. ✖ 9 A

2. ✔ 5 A

3. ✖ 3 A

4. ✖ 1 A

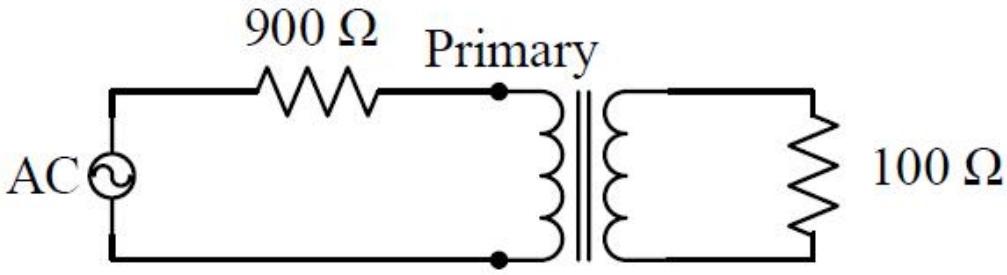

Question Number : 14 Question Id : 5113468654 Question Type : MCQ Option Shuffling : Yes Display Question Number : Yes Single Line Question Option : No Option Orientation : Vertical

Consider the circuit shown in the given figure. For maximum power transfer to the load, the primary to secondary turns ratio must be

Options :

1. ✖ 9:1

2. ✖ 3:1

3. ✔ 1:3

4. ✖ 1:9

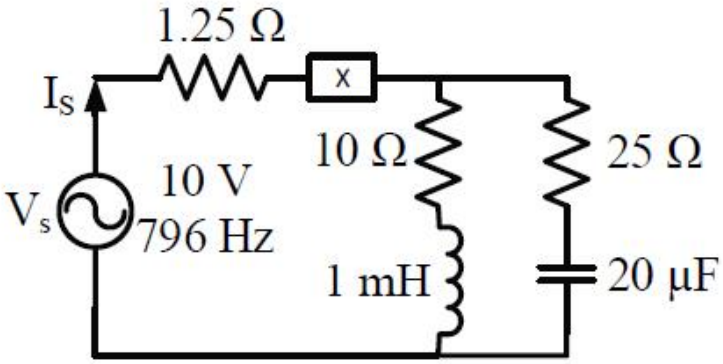

Question Number : 15 Question Id : 5113468655 Question Type : MCQ Option Shuffling : Yes Display Question Number : Yes Single Line Question Option : No Option Orientation : Vertical

Determine the source current (I_s) given in the below circuit, when the value of 'X' puts the source current in phase with the source voltage (V_s).

Options :

1. ✖ 0.95 A

2. ✔ 1.05 A

3. ✖ 0.85 A

4. ✖ 1.15 A

Question Number : 16 Question Id : 5113468656 Question Type : MCQ Option Shuffling : Yes Display Question Number : Yes Single Line Question Option : No Option Orientation : Vertical

The current through the current coil of a wattmeter is given by $i = (1 + 2\ \sin\omega t)$ A and the voltage across the pressure coil is $v = (2 + 3\ \sin 2\,\omega t)$ V. The wattmeter will read

Options :

1. ✖ 8 W

2. ✖ 5.05 W

3. ✔ 2 W

4. ✖ 1 W

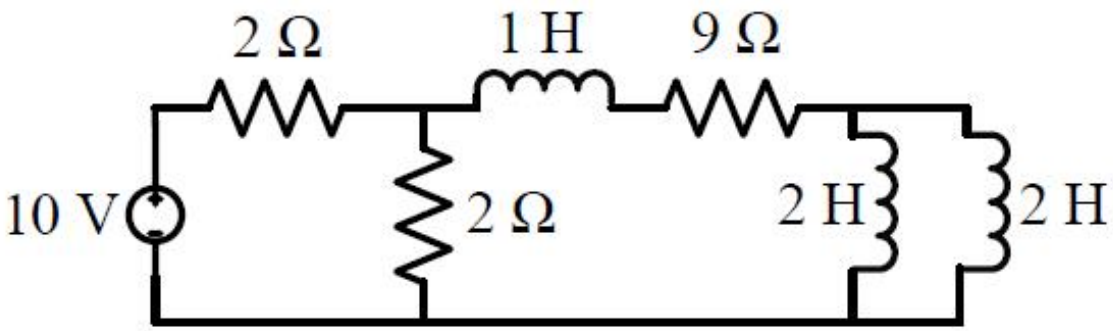

Question Number : 17 Question Id : 5113468657 Question Type : MCQ Option Shuffling : Yes Display Question Number : Yes Single Line Question Option : No Option Orientation : Vertical

The time constant of the given network is

Options :

1. ✖ 1 S

2. ✔ 0.5 S

3. ✖ 2 S

4. ✖ 5 S

Question Number : 18 Question Id : 5113468658 Question Type : MCQ Option Shuffling : Yes Display Question Number : Yes Single Line Question Option : No Option Orientation : Vertical

An ideal transformer has turns ratio of 2:1. Considering high voltage side as port 1 and low voltage side as port 2, the transmission line parameters of the transformer will be

Options :

1. ✖ $\begin{bmatrix} 0 & -2 \\ 0.5 & 0 \end{bmatrix}$

2. ✖ $\begin{bmatrix} -2 & 0 \\ 0 & -0.5 \end{bmatrix}$

3. ✔ $\begin{bmatrix} 2 & 0 \\ 0 & 0.5 \end{bmatrix}$

4. ✖ $\begin{bmatrix} 0.5 & 0 \\ 0 & 2 \end{bmatrix}$

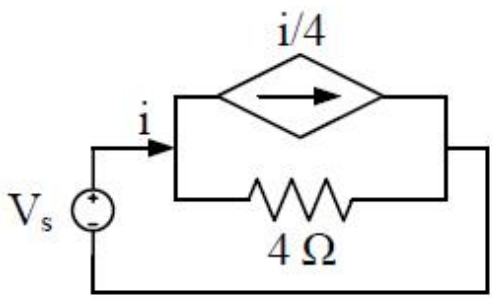

Question Number : 19 Question Id : 5113468659 Question Type : MCQ Option Shuffling : Yes Display Question Number : Yes Single Line Question Option : No Option Orientation : Vertical

The network shown in the below figure, the effective resistance faced by the voltage source is,

Options :

1. ✖ 4 Ω

2. ✔ 3 Ω

3. ✖ 5 Ω

4. ✖ 10 Ω

Question Number : 20 Question Id : 5113468660 Question Type : MCQ Option Shuffling : Yes Display Question Number : Yes Single Line Question Option : No Option Orientation : Vertical

The number of 2 μF, 400 V capacitors needed to obtain a capacitance value of 1.5 μF rated for 1600 V is

Options :

1. ✔ 12

2. ✖ 8

3. ✖ 6

4. ✖ 4

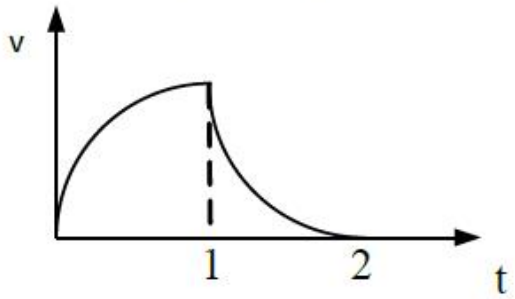

Question Number : 21 Question Id : 5113468661 Question Type : MCQ Option Shuffling : Yes Display Question Number : Yes Single Line Question Option : No Option Orientation : Vertical

A voltage wave is shown in below figure, where $v = 100(1 - e^{-10t})$ for $0 < t < 1$ and $v = 100e^{-10t}$ for $1 < t < 2$. Find the RMS value of the voltage wave up to t = 2.

Options :

1. ✖ 100 V

2. ✔ 65.25 V

3. ✖ 125.5 V

4. ✖ 85 V

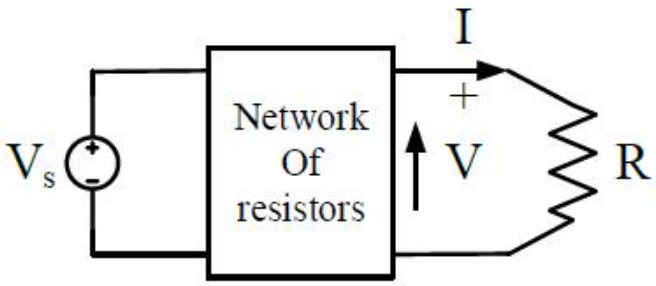

Question Number : 22 Question Id : 5113468662 Question Type : MCQ Option Shuffling : Yes Display Question Number : Yes Single Line Question Option : No Option Orientation : Vertical

A two port network has been shown in below figure, where the block represents a network of resistors. A resistance is connected at the output. The given conditions of the network are

i. When $R = \infty, V = 10$ V

ii. When $R = 0, I = 5$ A

Find the new value of V when $R = 8\ \Omega$.

Options :

1. ✖ 10 V

2. ✖ 5 V

3. ✔ 8 V

4. ✖ 15 V

Question Number : 23 Question Id : 5113468663 Question Type : MCQ Option Shuffling : Yes Display Question Number : Yes Single Line Question Option : No Option Orientation : Vertical

Three resistors of value 2 KΩ, 5 KΩ and 10 KΩ are connected in series and a 20 V dc supply is applied across the series combination. A voltmeter of internal resistance 10 KΩ reads V_1 volts across the 5 KΩ resistor and V_2 across the 10 KΩ resistor. Which of the following statements is true?

Options :

1. ✖ $V_1 = 2V_2$

2. ✖ $V_1 = \frac{V_2}{2}$

3. ✖ $V_1 < \frac{V_2}{2}$

4. ✔ $V_1 > \frac{V_2}{2}$

Question Number : 24 Question Id : 5113468664 Question Type : MCQ Option Shuffling : Yes Display Question Number : Yes Single Line Question Option : No Option Orientation : Vertical

Two infinite parallel planes carry equal but opposite uniform charge densities, σ coulomb/m^2 on $y = 0$ plane and $-\sigma$ coulomb/m^2 on $y = 3$ plane. Then, the Electric field on the y-axis at $y = 1.5$ m is

Options :

1. ✖ $\vec{E} = -\frac{\sigma}{\varepsilon_0}\hat{y}$

2. ✔ $\vec{E} = \frac{\sigma}{\varepsilon_0}\hat{y}$

3. ✖ $\vec{E} = -\frac{\sigma}{3\varepsilon_0}\hat{y}$

4. ✖ $\vec{E} = \frac{\sigma}{3\varepsilon_0}\hat{x}$

Question Number : 25 Question Id : 5113468665 Question Type : MCQ Option Shuffling : Yes Display Question Number : Yes Single Line Question Option : No Option Orientation : Vertical

If a uniformly charged spherical shell whose radius is R and whose total charge is q, then the potential at $\frac{R}{2}$, is _____. Use infinity as reference.

Options :

1. ✖ $V = \frac{q}{2\pi\varepsilon_0 R}$

2. ✖ $V = 0$

3. ✔ $V = \frac{q}{4\pi\varepsilon_0 R}$

4. ✖ $V = \infty$

Question Number : 26 Question Id : 5113468666 Question Type : MCQ Option Shuffling : Yes Display Question Number : Yes Single Line Question Option : No Option Orientation : Vertical

If a Gaussian surface of radius is R is enclosed by $-2q$ at centre and q at $\frac{R}{2}$, then the surface integral of the Electric fields produced by these charges over the Gaussian surface is

Options :

1. ✖ q
2. ✖ $-q$
3. ✖ $\frac{q}{\varepsilon_0}$
4. ✔ $-\frac{q}{\varepsilon_0}$

Question Number : 27 Question Id : 5113468667 Question Type : MCQ Option Shuffling : Yes Display Question Number : Yes Single Line Question Option : No Option Orientation : Vertical

The capacitance per unit length of two coaxial metal cylindrical tubes of radii a and b is… ($a > b$, and $V(b)$ is at higher potential)

Options :

1. ✖ $\frac{2\pi\varepsilon_0}{\ln\left(\frac{b}{a}\right)}$
2. ✔ $\frac{2\pi\varepsilon_0}{\ln\left(\frac{a}{b}\right)}$
3. ✖ $\frac{4\pi\varepsilon_0}{\ln\left(\frac{b}{a}\right)}$
4. ✖ $\frac{4\pi\varepsilon_0}{\ln\left(\frac{a}{b}\right)}$

Question Number : 28 Question Id : 5113468668 Question Type : MCQ Option Shuffling : Yes Display Question Number : Yes Single Line Question Option : No Option Orientation : Vertical

The magneto static field is produced due to

Options :

1. ✖ stationary charges only
2. ✖ charges are moving with variable velocity only

3. ✔ steady currents only

4. ✖ moving charges of variable velocity ad steady currents

Question Number : 29 Question Id : 5113468669 Question Type : MCQ Option Shuffling : Yes Display Question Number : Yes Single Line Question Option : No Option Orientation : Vertical

The magnetic field on the $x > 0$ due to an infinite uniform surface current $\vec{K} = -k\,\hat{z}$, flowing over the $y - z$ plane (i.e., $x = 0$ plane) is

Options :

1. ✖ $\vec{B} = \frac{\mu_0}{2} k\,\hat{x}$

2. ✔ $\vec{B} = \frac{\mu_0}{2} k\,\hat{y}$

3. ✖ $\vec{B} = -\frac{\mu_0}{2} k\,\hat{y}$

4. ✖ $\vec{B} = -\frac{\mu_0}{2} k\,\hat{x}$

Question Number : 30 Question Id : 5113468670 Question Type : MCQ Option Shuffling : Yes Display Question Number : Yes Single Line Question Option : No Option Orientation : Vertical

The self inductance per unit length of long solenoid, of radius R, carrying n turns per unit length is

Options :

1. ✖ $L = \mu_0 n \pi R^2$

2. ✖ $L = 2\mu_0 n \pi R^2$

3. ✔ $L = \mu_0 n^2 \pi R^2$

4. ✖ $L = 2\mu_0 n^2 \pi R^2$

Question Number : 31 Question Id : 5113468671 Question Type : MCQ Option Shuffling : Yes Display Question Number : Yes Single Line Question Option : No Option Orientation : Vertical

Step response of a first order system is

Options :

1. ✔ exponential

2. ✖ linear

3. ✖ triangular

4. ✖ sinusoidal

Question Number : 32 Question Id : 5113468672 Question Type : MCQ Option Shuffling : Yes Display Question Number : Yes Single Line Question Option : No Option Orientation : Vertical

The input signal for frequency response analysis of a linear time invariant system is

Options :

1. ✖ step input

2. ✔ sinusoidal input

3. ✖ triangular input

4. ✖ impulse

Question Number : 33 Question Id : 5113468673 Question Type : MCQ Option Shuffling : Yes Display Question Number : Yes Single Line Question Option : No Option Orientation : Vertical

The dc gain of $G(s) = 12/(s+2)(s+3)$ is

Options :

1. ✔ 2

2. ✖ 12

3. ✖ 6

4. ✖ 1

Question Number : 34 Question Id : 5113468674 Question Type : MCQ Option Shuffling : Yes Display Question Number : Yes Single Line Question Option : No Option Orientation : Vertical

An impulse is applied to a system whose time response is e^{-t}. The transfer function is

Options :

1. ✖ 1/s

2. ✔ 1/(1+s)

3. ✖ 1/(1-s)

4. ✖ s/(1+s)

Question Number : 35 Question Id : 5113468675 Question Type : MCQ Option Shuffling : Yes Display Question Number : Yes Single Line Question Option : No Option Orientation : Vertical

An RC series circuit with the output voltage taken across the capacitor is a

Options :

1. ✔ lag compensator

2. ✖ lead compensator

3. ✖ lag-lead compensator

4. ✖ proportional controller

Question Number : 36 Question Id : 5113468676 Question Type : MCQ Option Shuffling : Yes Display Question Number : Yes Single Line Question Option : No Option Orientation : Vertical

Error series gives the value of

Options :

1. ✖ steady state error

2. ✖ error constants

3. ✔ time variation of error

4. ✖ overshoot

Question Number : 37 Question Id : 5113468677 Question Type : MCQ Option Shuffling : Yes Display Question Number : Yes Single Line Question Option : No Option Orientation : Vertical

Phase margin is calculated at

Options :

1. ✔ gain cross-over frequency

2. ✖ phase cross-over frequency

3. ✖ resonant frequency

4. ✖ any frequency

Question Number : 38 Question Id : 5113468678 Question Type : MCQ Option Shuffling : Yes Display Question Number : Yes Single Line Question Option : No Option Orientation : Vertical

For under damped situation,

Options :

1. ✖ phase changes gradually at resonant frequency

2. ✖ phase remains constant around resonant frequency

3. ✔ phase changes abruptly at resonant frequency

4. ✖ phase is constant at all frequencies

Question Number : 39 Question Id : 5113468679 Question Type : MCQ Option Shuffling : Yes Display Question Number : Yes Single Line Question Option : No Option Orientation : Vertical

PI controller is a

Options :

1. ✖ lead compensator

2. ✔ lag compensator

3. ✖ lag-lead compensator

4. ✖ high pass filter

Question Number : 40 Question Id : 5113468680 Question Type : MCQ Option Shuffling : Yes Display Question Number : Yes Single Line Question Option : No Option Orientation : Vertical

Lyapunov's stability criterion is used for

Options :

1. ✖ linear systems only

2. ✖ non-linear systems only

3. ✔ linear and non linear systems

4. ✖ time varying systems only

Question Number : 41 Question Id : 5113468681 Question Type : MCQ Option Shuffling : Yes Display Question Number : Yes Single Line Question Option : No Option Orientation : Vertical

For the system given by $dx_1/dt = x_1 + x_2 + u$, $dx_2/dt = -2x_1 - x_2 + u$, and $y = x_1$

Options :

1. ✔ is observable

2. ✖ not observable

3. ✖ observability is uncertain

4. ✖ observability can't be decided

Question Number : 42 Question Id : 5113468682 Question Type : MCQ Option Shuffling : Yes Display Question Number : Yes Single Line Question Option : No Option Orientation : Vertical

Expression for transfer function in state space representation is given by

Options :

1. ✖ $C(SI - A)^{-1}$

2. ✖ $(SI-A)^{-1}$

3. ✔ $C(SI - A)^{-1}B$

4. ✖ $(SI - A)^{-1}B$

Question Number : 43 Question Id : 5113468683 Question Type : MCQ Option Shuffling : Yes Display Question Number : Yes Single Line Question Option : No Option Orientation : Vertical

If $\Phi(t)$ is the state transition matrix, then which of the following is correct?

Options :

1. ✖ $\Phi(0) = I$

2. ✖ $\Phi^{-1}(t) = \Phi(-t)$

3. ✖ $[\Phi(t)]^K = \Phi(Kt)$

4. ✔ $\Phi^{-1}(t) = \Phi(t)$

Question Number : 44 Question Id : 5113468684 Question Type : MCQ Option Shuffling : Yes Display Question Number : Yes Single Line Question Option : No Option Orientation : Vertical

Phase shift due to pole at origin is

Options :

1. ✔ -90^0 irrespective of frequency

2. ✖ varies linearly from 0^0 to 90^0

3. ✖ varies linearly from 0^0 to -90^0

4. ✖ $+90^0$ irrespective of frequency

Question Number : 45 Question Id : 5113468685 Question Type : MCQ Option Shuffling : Yes Display Question Number : Yes Single Line Question Option : No Option Orientation : Vertical

For a unity feedback second order system, percentage overshoot is

Options :

1. ✖ $\exp(-\zeta)$

2. ✔ $\exp(-\zeta\pi/\sqrt{1-\zeta^2})$

3. ✖ $\exp(\zeta\pi/\sqrt{1-\zeta^2})$

4. ✖ $\exp(1/\sqrt{1-\zeta^2})$

Question Number : 46 Question Id : 5113468686 Question Type : MCQ Option Shuffling : Yes Display Question Number : Yes Single Line Question Option : No Option Orientation : Vertical

A transmission line has a reactance of 1 pu is operating at $V_s = V_r = 1$ pu. The generator is connected at source end which is delivering 0.5 pu of active power and the transmission line is compensated with a series capacitance of 0.5 pu. Find the load angle with series capacitance compensation?

Options :

1. ✔ 14.5°

2. ✖ 29°

3. ✖ 35.5°

4. ✖ 10.5°

Question Number : 47 Question Id : 5113468687 Question Type : MCQ Option Shuffling : Yes Display Question Number : Yes Single Line Question Option : No Option Orientation : Vertical

Specified quantities of Load bus are

Options :

1. ✔ P and Q

2. ✖ V and δ

3. ✖ P and δ

4. ✖ P and V

Question Number : 48 Question Id : 5113468688 Question Type : MCQ Option Shuffling : Yes Display Question Number : Yes Single Line Question Option : No Option Orientation : Vertical

Range of accelerating factor is

Options :

1. ✖ 50 to 100

2. ✖ 1 to 10

3. ✔ 1.4 to 1.8

4. ✖ 10.8 to 11.2

Question Number : 49 Question Id : 5113468689 Question Type : MCQ Option Shuffling : Yes Display Question Number : Yes Single Line Question Option : No Option Orientation : Vertical

For n bus power system, size of Y bus matrix is

Options :

1. ✔ $(n-1)\times(n-1)$

2. ✖ $(n-2)\times(n-2)$

3. ✖ $n\times n$

4. ✖ $(n-1)\times(n-2)$

Question Number : 50 Question Id : 5113468690 Question Type : MCQ Option Shuffling : Yes Display Question Number : Yes Single Line Question Option : No Option Orientation : Vertical

With same maximum voltage to earth, which ac system (with p.f. 0.8) will require more copper as compared to dc 2 wire system

Options :

1. ✖ single phase. 2 wire (mid point earthed)

2. ✖ single phase. 3 wire (neutral=1/2 outer)

3. ✖ three phase three wire

4. ✔ three phase-four wire (neutral = outer)

Question Number : 51 Question Id : 5113468691 Question Type : MCQ Option Shuffling : Yes Display Question Number : Yes Single Line Question Option : No Option Orientation : Vertical

Corona usually occurs when the electrostatic stress in the air around the conductor succeeds

Options :

1. ✔ 30 kV (maximum value)/cm

2. ✖ 22 kV (maximum value)/cm

3. ✖ 11 kV (rms value)/cm

4. ✖ 6.6 kv (rms value)/cm

Question Number : 52 Question Id : 5113468692 Question Type : MCQ Option Shuffling : Yes Display Question Number : Yes Single Line Question Option : No Option Orientation : Vertical

The inductance of a single phase two wire line is given by (D is the distance between conductors and 2r is the diameter of conductor)

Options :

1. ✔ 0.4 $\log_e$ (D/r) mH/km

2. ✖ 0.55 $\log_e$ (D/r) mH/km

3. ✖ 0.4 $\log_e$ (r/D) mH/km

4. ✖ 0.55 $\log_e$ (r/D) mH/km

Question Number : 53 Question Id : 5113468693 Question Type : MCQ Option Shuffling : Yes Display Question Number : Yes Single Line Question Option : No Option Orientation : Vertical

For high voltage, ac circuit breakers, the rated short circuit current is passed for

Options :

1. ✖ 0.01 sec
2. ✖ 0.1 sec
3. ✔ 3 seconds
4. ✖ 30 seconds

Question Number : 54 Question Id : 5113468694 Question Type : MCQ Option Shuffling : Yes Display Question Number : Yes Single Line Question Option : No Option Orientation : Vertical

In a vacuum circuit breaker, the vacuum is of the order of

Options :

1. ✖ 10mm Hg
2. ✖ 10^{-2}mmHg
3. ✖ 10^{-6} mmHg
4. ✔ 10^{-9}mmHg

Question Number : 55 Question Id : 5113468695 Question Type : MCQ Option Shuffling : Yes Display Question Number : Yes Single Line Question Option : No Option Orientation : Vertical

Power generation equipment in a thermal power plant costs Rs.15,75,000 and has a useful life of 25 years. If the salvage value of the plant be Rs.75,000 and the rate of annual compound interest be 5% the amount of annual installment by straight line method in Rs. will be

Options :

1. ✖ 30,000
2. ✔ 60,000
3. ✖ 60,500
4. ✖ 60,750

Question Number : 56 Question Id : 5113468696 Question Type : MCQ Option Shuffling : Yes Display Question Number : Yes Single Line Question Option : No Option Orientation : Vertical

Two steam turbines each of 20,000 kW capacity drive a total load of 30,000 kW. The steam rates in kilogram per hour are

$T_{P1} = 2000 + 10 P_1 - 0.0001 P_1^2$ and $T_{P2} = 2000 + 10 P_2 - 0.0001 P_2^2$

The best division of the load will be

Options :

1. ✔ T_{P1} =20,000 kW, T_{P2} = 10,000 kW
2. ✖ T_{P1} =10,000 kW, T_{P2} = 20,000 kW
3. ✖ T_{P1} =15,000 kW, T_{P2} = 15,000 kW
4. ✖ T_{P1} =30,000 kW, T_{P2} = 0

Question Number : 57 Question Id : 5113468697 Question Type : MCQ Option Shuffling : Yes Display Question Number : Yes Single Line Question Option : No Option Orientation : Vertical

A thermal power station was designed to burn coal containing 12% ash. When the plant actually started operating coal having 22% ash was made available. Which unit of the plant will need major modifications?

Options :

1. ✖ Water treatment plant
2. ✖ Pulverizing unit
3. ✔ Ash handling unit
4. ✖ Cooling towers.

Question Number : 58 Question Id : 5113468698 Question Type : MCQ Option Shuffling : Yes Display Question Number : Yes Single Line Question Option : No Option Orientation : Vertical

What is the expression for fault current in line to line fault?

Options :

1. ✔ $I_f = \sqrt{3} * E_a / (Z_1 + Z_2)$
2. ✖ $I_f = 3 * E_a / (Z_1 + Z_2)$

3. ✖ $I_f = \sqrt{3} * E_a / (Z_1 + Z_2 + Z_0)$

4. ✖ $I_f = 3 * E_a / (Z_1 + Z_2 + Z_0)$

Question Number : 59 Question Id : 5113468699 Question Type : MCQ Option Shuffling : Yes Display Question Number : Yes Single Line Question Option : No Option Orientation : Vertical

What will be the sum of ($I_B + I_Y$) in case of line to line fault, if the fault is occurring in the B and Y lines?

Options :

1. ✖ ∞

2. ✔ 0

3. ✖ 1

4. ✖ I_R

Question Number : 60 Question Id : 5113468700 Question Type : MCQ Option Shuffling : Yes Display Question Number : Yes Single Line Question Option : No Option Orientation : Vertical

Which method of voltage control is applied for long line AC transmissions?

Options :

1. ✖ Switching by shunt capacitors

2. ✖ Tap changing transformers

3. ✔ Switching by shunt reactors

4. ✖ Static Var sources

Question Number : 61 Question Id : 5113468701 Question Type : MCQ Option Shuffling : Yes Display Question Number : Yes Single Line Question Option : No Option Orientation : Vertical

Spot welding is used to weld metal pieces whose thickness

Options :

1. ✖ Should be greater than 12 mm

2. ✖ Greater than 20 mm

3. ✖ Lies between 15 to 20 mm

4. ✔ Lesser than 12 mm

Question Number : 62 Question Id : 5113468702 Question Type : MCQ Option Shuffling : Yes Display Question Number : Yes Single Line Question Option : No Option Orientation : Vertical

In fluorescent lamp one capacitor is connected across the lamp circuit and another is connected across the starter. Then

Options :

1. ✖ Both the capacitors are used for improving power factor

2. ✖ Both the capacitors are used for reducing radio interference

3. ✔ Former capacitor is used for improving power factor and later is used for reducing radio interference

4. ✖ Former capacitor is used for reducing radio interference and later is used for improving power factor

Question Number : 63 Question Id : 5113468703 Question Type : MCQ Option Shuffling : Yes Display Question Number : Yes Single Line Question Option : No Option Orientation : Vertical

The main electrode of high pressure mercury vapour lamp is made up of

Options :

1. ✔ Tungsten

2. ✖ Hard glass

3. ✖ Quartz

4. ✖ Bronze

Question Number : 64 Question Id : 5113468704 Question Type : MCQ Option Shuffling : Yes Display Question Number : Yes Single Line Question Option : No Option Orientation : Vertical

The practical luminous efficiency of the sodium vapour lamp is of the order of

Options :

1. ✖ 25 to 40 lumens per watt

2. ✖ 40 to 45 lumens per watt

3. ✔ 45 to 50 lumens per watt

4. ✖ 60 to 67 lumens per watt

Question Number : 65 Question Id : 5113468705 Question Type : MCQ Option Shuffling : Yes Display Question Number : Yes Single Line Question Option : No Option Orientation : Vertical

For best visual performance, the range of brightness within the field of vision

Options :

1. ✔ Should be less than 3:1

2. ✖ Should be greater than 3:1

3. ✖ Should be less than 1:3

4. ✖ Should be greater than 1:3

Question Number : 66 Question Id : 5113468706 Question Type : MCQ Option Shuffling : Yes Display Question Number : Yes Single Line Question Option : No Option Orientation : Vertical

Voltage required for butt welding is

Options :

1. ✖ 22 to 30 V

2. ✖ 8 to 15 V

3. ✖ 15 to 22 V

4. ✔ 2 to 8 V

Question Number : 67 Question Id : 5113468707 Question Type : MCQ Option Shuffling : Yes Display Question Number : Yes Single Line Question Option : No Option Orientation : Vertical

The heat required by the weld is produced due to the contact resistance between the two pieces and is

Options :

1. ✖ Directly proportional to the current

2. ✔ Directly proportional to the square of the current

3. ✖ Inversely proportional to the square of the current

4. ✖ Inversely proportional to the current

Question Number : 68 Question Id : 5113468708 Question Type : MCQ Option Shuffling : Yes Display Question Number : Yes Single Line Question Option : No Option Orientation : Vertical

Which among the following is mechanical braking?

Options :

1. ✔ Pneumatic braking

2. ✖ Plugging

3. ✖ Dynamic braking

4. ✖ Regenerative braking

Question Number : 69 Question Id : 5113468709 Question Type : MCQ Option Shuffling : Yes Display Question Number : Yes Single Line Question Option : No Option Orientation : Vertical

For regenerative braking, the motor which is not suitable is

Options :

1. ✖ DC shunt motor

2. ✖ DC compound motor

3. ✔ DC series motor

4. ✖ AC shunt motor

Question Number : 70 Question Id : 5113468710 Question Type : MCQ Option Shuffling : Yes Display Question Number : Yes Single Line Question Option : No Option Orientation : Vertical

Swamping resistance is used to compensate error due to

Options :

1. ✖ Stray magnetic field.

2. ✔ Temperature variations.

3. ✖ Large supply variations.

4. ✖ Eddy current

Question Number : 71 Question Id : 5113468711 Question Type : MCQ Option Shuffling : Yes Display Question Number : Yes Single Line Question Option : No Option Orientation : Vertical

Hay's Bridge is suitable for the measurement of:

Options :

1. ✔ Inductances with Q>10.

2. ✖ Inductances with Q<10.

3. ✖ Capacitors with high dissipation factor.

4. ✖ Capacitors with low dissipation factor.

Question Number : 72 Question Id : 5113468712 Question Type : MCQ Option Shuffling : Yes Display Question Number : Yes Single Line Question Option : No Option Orientation : Vertical

In a single phase induction type energy meter, the lag adjustment is affected to

Options :

1. ✖ Make the series magnet flux to lag behind the applied voltage by 90°

2. ✔ The shunt magnet flux to lag behind the applied voltage by 90°

3. ✖ The shunt magnet flux in phase with the applied voltage

4. ✖ The series magnet flux in phase with the applied voltage.

Question Number : 73 Question Id : 5113468713 Question Type : MCQ Option Shuffling : Yes Display Question Number : Yes Single Line Question Option : No Option Orientation : Vertical

Dead time of the instrument is

Options :

1. ✔ the time required by an instrument to being to respond to a change in the measurand.

2. ✖ the time required by an instrument to warm up initially.

3. ✖ the largest change of input quantity for which there is no output of the instrument.

4. ✖ the time required by an instrument to being to respond to no charge in the measured.

Question Number : 74 Question Id : 5113468714 Question Type : MCQ Option Shuffling : Yes Display Question Number : Yes Single Line Question Option : No Option Orientation : Vertical

A CRO screen has 10 divisions on the horizontal scale. If a voltage signal $5\sin(314t + 45^0)$ is examined with a line base setting of 5 ms/division, the number of cycle of signal displayed on the screen will be

Options :

1. ✖ 0.5 cycle

2. ✔ 2.5 cycle

3. ✖ 5 cycle

4. ✖ 10 cycle

Question Number : 75 Question Id : 5113468715 Question Type : MCQ Option Shuffling : Yes Display Question Number : Yes Single Line Question Option : No Option Orientation : Vertical

A digital voltmeter has 4 ½ digit display. The 1 V range can read upto

Options :

1. ✖ 1.000

2. ✖ 1.111

3. ✔ 1.999

4. ✖ 1999

Question Number : 76 Question Id : 5113468716 Question Type : MCQ Option Shuffling : Yes Display Question Number : Yes Single Line Question Option : No Option Orientation : Vertical

The purpose of providing a mirror behind the pointer in a measuring instrument is

Options :

1. ✖ The scale is illuminated through mirror.

2. ✖ With the help of mirror it can be seen whether the pointer is bent or not.

3. ✖ The mirror is semi-transparent so as to allow the observation of the interior of the instrument.

4. ✔ Reading error due to inclined observations are eliminated by removing parallax between the pointer and its image in the mirror.

Question Number : 77 Question Id : 5113468717 Question Type : MCQ Option Shuffling : Yes Display Question Number : Yes Single Line Question Option : No Option Orientation : Vertical

The resolution of a digital ammeter with 3 digital display is

Options :

1. ✖ 1/10000
2. ✔ 1/1000
3. ✖ 1/ 4
4. ✖ 1/ 3

Question Number : 78 Question Id : 5113468718 Question Type : MCQ Option Shuffling : Yes Display Question Number : Yes Single Line Question Option : No Option Orientation : Vertical

A drive system with T, T_1 and ω as motor torque, load torque, and speed respectively, is stable if

Options :

1. ✖ $dT_1/d\omega = dT/d\omega$
2. ✖ $dT/d\omega > dT_1/d\omega$
3. ✔ $dT_1/d\omega > dT/d\omega$
4. ✖ $dT_1/d\omega = 2.dT/d\omega$

Question Number : 79 Question Id : 5113468719 Question Type : MCQ Option Shuffling : Yes Display Question Number : Yes Single Line Question Option : No Option Orientation : Vertical

In self-controlled synchronous motor, inverter frequency is determined

Options :

1. ✖ independently
2. ✔ by shaft speed
3. ✖ by grid frequency
4. ✖ arbitrarily

Question Number : 80 Question Id : 5113468720 Question Type : MCQ Option Shuffling : Yes Display Question Number : Yes Single Line Question Option : No Option Orientation : Vertical

Compared to buck converter, boost converter requires

Options :

1. ✖ smaller filter capacitor

2. ✔ larger filter capacitor

3. ✖ equal value capacitor

4. ✖ very small capacitor

Question Number : 81 Question Id : 5113468721 Question Type : MCQ Option Shuffling : Yes Display Question Number : Yes Single Line Question Option : No Option Orientation : Vertical

The air-gap voltage of induction motor is 108 V at 60 Hz. For operating at 40 Hz air-gap voltage is

Options :

1. ✔ 72 V

2. ✖ 62 V

3. ✖ 88 V

4. ✖ 98 V

Question Number : 82 Question Id : 5113468722 Question Type : MCQ Option Shuffling : Yes Display Question Number : Yes Single Line Question Option : No Option Orientation : Vertical

Asynchronous PWM is used for frequency modulation index greater than

Options :

1. ✖ 11

2. ✔ 21

3. ✖ 31

4. ✖ 41

Question Number : 83 Question Id : 5113468723 Question Type : MCQ Option Shuffling : Yes Display Question Number : Yes Single Line Question Option : No Option Orientation : Vertical

Two silicon diodes D1 and D2 are connected in series. If 1V DC is applied across it, then which of the following statement is correct?

Options :

1. ✖ Both are forward biased

2. ✖ D1 is forward biased and D2 is reverse biased

3. ✔ Both are reversed biased

4. ✖ D1 is reverse biased and D2 is forward biased

Question Number : 84 Question Id : 5113468724 Question Type : MCQ Option Shuffling : Yes Display Question Number : Yes Single Line Question Option : No Option Orientation : Vertical

The stability factor of self biasing circuit is

Options :

1. ✖ 0

2. ✔ 1

3. ✖ 100

4. ✖ 10

Question Number : 85 Question Id : 5113468725 Question Type : MCQ Option Shuffling : Yes Display Question Number : Yes Single Line Question Option : No Option Orientation : Vertical

Which among the following is an output provided by transresistance amplifier?

Options :

1. ✖ Output current proportional to signal voltage

2. ✔ Output voltage proportional to signal current

3. ✖ Output voltage proportional to input voltage

4. ✖ Output current proportional to signal current

Question Number : 86 Question Id : 5113468726 Question Type : MCQ Option Shuffling : Yes Display Question Number : Yes Single Line Question Option : No Option Orientation : Vertical

Another name for a unity gain amplifier is

Options :

1. ✖ difference amplifier

2. ✖ comparator

3. ✖ single ended

4. ✔ voltage follower

Question Number : 87 Question Id : 5113468727 Question Type : MCQ Option Shuffling : Yes Display Question Number : Yes Single Line Question Option : No Option Orientation : Vertical

Op-amps used as high- and low-pass filter circuits employ which configuration?

Options :

1. ✖ non-inverting

2. ✖ comparator

3. ✖ open-loop

4. ✔ inverting

Question Number : 88 Question Id : 5113468728 Question Type : MCQ Option Shuffling : Yes Display Question Number : Yes Single Line Question Option : No Option Orientation : Vertical

What starts a free-running multivibrator?

Options :

1. ✖ a trigger

2. ✖ an input signal

3. ✖ an external circuit

4. ✔ nothing

Question Number : 89 Question Id : 5113468729 Question Type : MCQ Option Shuffling : Yes Display Question Number : Yes Single Line Question Option : No Option Orientation : Vertical

The time period of a monostable 555 multivibrator is given by

Options :

1. ✖ $T = 0.33RC$

2. ✔ $T = 1.1RC$

3. ✖ T = 3RC

4. ✖ T = RC

Question Number : 90 Question Id : 5113468730 Question Type : MCQ Option Shuffling : Yes Display Question Number : Yes Single Line Question Option : No Option Orientation : Vertical

Which of the following circuit is a Parallel-to-Serial converter?

Options :

1. ✔ Digital Counter

2. ✖ Decoder

3. ✖ Demultiplexer

4. ✖ Multiplexer

Question Number : 91 Question Id : 5113468731 Question Type : MCQ Option Shuffling : Yes Display Question Number : Yes Single Line Question Option : No Option Orientation : Vertical

With four Boolean variables, how many Boolean expressions can be formed?

Options :

1. ✔ 16

2. ✖ 256

3. ✖ 1024

4. ✖ 64K

Question Number : 92 Question Id : 5113468732 Question Type : MCQ Option Shuffling : Yes Display Question Number : Yes Single Line Question Option : No Option Orientation : Vertical

In which configuration a dead band condition occurs in Schmitt trigger

Options :

1. ✖ Differential amplifier with positive feedback

2. ✖ Voltage follower with positive feedback

3. ✔ Comparator with positive feedback

4. ✖ Comparator with negative feedback

Question Number : 93 Question Id : 5113468733 Question Type : MCQ Option Shuffling : Yes Display Question Number : Yes Single Line Question Option : No Option Orientation : Vertical

Astable multivibrator is _____ in any state.

Options :

1. ✖ Stable

2. ✔ Unstable

3. ✖ Saturated

4. ✖ Stable & Saturated

Question Number : 94 Question Id : 5113468734 Question Type : MCQ Option Shuffling : Yes Display Question Number : Yes Single Line Question Option : No Option Orientation : Vertical

A 4-bit R/2R digital-to-analog (DAC) converter has a reference of 5 volts. What is the analog output for the input code 0101?

Options :

1. ✖ 0.3125 V

2. ✔ 3.125 V

3. ✖ 0.78125 V

4. ✖ –3.125 V

Question Number : 95 Question Id : 5113468735 Question Type : MCQ Option Shuffling : Yes Display Question Number : Yes Single Line Question Option : No Option Orientation : Vertical

In 8085 which addressing made is called inherent addressing?

Options :

1. ✖ Direct

2. ✖ Register

3. ✔ Implicit

4. ✖ Immediate

Question Number : 96 Question Id : 5113468736 Question Type : MCQ Option Shuffling : Yes Display Question Number : Yes Single Line Question Option : No Option Orientation : Vertical

For an SCR, gate cathode characteristic is a straight line of 130. For triggered source voltage of 15 V and allowable gate power dissipation of 0.5 W, compute the gate source resistance

Options :

1. ✔ 111.9 Ω

2. ✖ 11.19 Ω

3. ✖ 108 Ω

4. ✖ 115 Ω

Question Number : 97 Question Id : 5113468737 Question Type : MCQ Option Shuffling : Yes Display Question Number : Yes Single Line Question Option : No Option Orientation : Vertical

An autotransformer having a transformation ratio of 0.8 supplied a load of 20 kW. The power transferred inductively from the primary to the secondary is

Options :

1. ✖ 20 kW

2. ✖ 16 kW

3. ✔ 4 kW

4. ✖ zero

Question Number : 98 Question Id : 5113468738 Question Type : MCQ Option Shuffling : Yes Display Question Number : Yes Single Line Question Option : No Option Orientation : Vertical

A 220 V, 50 Hz single-phase transformer has eddy current loss of 120 W. If the transformer is operated from 440 V, 50 Hz supply main then the eddy current loss will be

Options :

1. ✖ 120 W

2. ✖ 240 W

3. ✖ 360 W

4. ✔ 480 W

Question Number : 99 Question Id : 5113468739 Question Type : MCQ Option Shuffling : Yes Display Question Number : Yes Single Line Question Option : No Option Orientation : Vertical

A lap wound dc machine has 800 conductors and 8 poles and the voltage induced per conductor is 2 V.

The machine generates a voltage of

Options :

1. ✖ 100 V
2. ✔ 200 V
3. ✖ 400 V
4. ✖ 800 V

Question Number : 100 Question Id : 5113468740 Question Type : MCQ Option Shuffling : Yes Display Question Number : Yes Single Line Question Option : No Option Orientation : Vertical

Due to armature reaction in a D.C. generator, the flux under leading pole tip

Options :

1. ✔ always increases
2. ✖ always decreases
3. ✖ may decrease or increase
4. ✖ remains unchanged

Question Number : 101 Question Id : 5113468741 Question Type : MCQ Option Shuffling : Yes Display Question Number : Yes Single Line Question Option : No Option Orientation : Vertical

If external resistance is added to the field of a DC shunt generator, it results in

Options :

1. ✔ decrease in the voltage of the generator
2. ✖ increase in the voltage of the generator
3. ✖ increase in the power delivered
4. ✖ increase in the speed of the generator

Question Number : 102 Question Id : 5113468742 Question Type : MCQ Option Shuffling : Yes Display Question Number : Yes Single Line Question Option : No Option Orientation : Vertical

A 220 V dc series motor takes 25 A when giving its rated output at 1500 rpm. Its resistance is 0.3 ohms. The value of resistance which must be added to obtain rated torque at 1000 rpm is

Options :

1. ✖ 1.9 ohms
2. ✔ 2.8 ohms
3. ✖ 3.6 ohms
4. ✖ 6 ohms

Question Number : 103 Question Id : 5113468743 Question Type : MCQ Option Shuffling : Yes Display Question Number : Yes Single Line Question Option : No Option Orientation : Vertical

A 200 V dc shunt motor delivers an output of 17 kW with an input of 20 kW. The field resistance is 50 Ω and armature resistance is 0.2 Ω. Maximum efficiency will be obtained when the total armature copper losses are equal to

Options :

1. ✖ 357 W
2. ✔ 1156 W
3. ✖ 1843 W
4. ✖ 2643 W

Question Number : 104 Question Id : 5113468744 Question Type : MCQ Option Shuffling : Yes Display Question Number : Yes Single Line Question Option : No Option Orientation : Vertical

A voltmeter gives 120 oscillations per minute when connected to the rotor of an induction motor. The stator frequency is 50 Hz. The slip of the motor is

Options :

1. ✖ 2%
2. ✖ 2.5%
3. ✔ 4%

4. ✖ 5%

Question Number : 105 Question Id : 5113468745 Question Type : MCQ Option Shuffling : Yes Display Question Number : Yes Single Line Question Option : No Option Orientation : Vertical

A 3-phase, 50 Hz squirrel cage induction motor takes a power input of 30 kW at its full load speed of 1440 rpm. Total stator losses are 1 kW. The slip and rotor ohmic losses at full load are _____ respectively.

Options :

1. ✖ 0.02, 600 W

2. ✖ 0.04, 580 W

3. ✔ 0.04, 1160 W

4. ✖ 0.04, 1200 W

Question Number : 106 Question Id : 5113468746 Question Type : MCQ Option Shuffling : Yes Display Question Number : Yes Single Line Question Option : No Option Orientation : Vertical

The starting current of an induction motor is five times the full load current while the full load slip is 4%. The ratio of starting torque to full load torque is

Options :

1. ✖ 0.6

2. ✖ 0.8

3. ✔ 1.0

4. ✖ 1.2

Question Number : 107 Question Id : 5113468747 Question Type : MCQ Option Shuffling : Yes Display Question Number : Yes Single Line Question Option : No Option Orientation : Vertical

Power factor of a synchronous motor is unity when the armature current is

Options :

1. ✖ zero

2. ✔ minimum

3. ✖ maximum

4. ✖ any value between minimum and maximum

Question Number : 108 Question Id : 5113468748 Question Type : MCQ Option Shuffling : Yes Display Question Number : Yes Single Line Question Option : No Option Orientation : Vertical

The speed of a 3-phase induction motor is controlled by controlling its supply frequency. If the speed of the machine is reduced by reducing the frequency by 50% of the rated frequency; to keep the flux in the machine constant, the motor voltage compared to rated voltage must be

Options :

1. ✖ increased by 25%

2. ✖ increased by 50%

3. ✔ decreased by 50%

4. ✖ decreased by 25%

Question Number : 109 Question Id : 5113468749 Question Type : MCQ Option Shuffling : Yes Display Question Number : Yes Single Line Question Option : No Option Orientation : Vertical

A 3-phase synchronous motor is connected to an infinite bus, operates at a leading pf. For a constant load torque, if excitation is increased,

Options :

1. ✖ both load angle δ and power factor angle θ decrease

2. ✖ δ and θ increase

3. ✖ δ increases but θ decreases

4. ✔ δ decreases but θ increases

Question Number : 110 Question Id : 5113468750 Question Type : MCQ Option Shuffling : Yes Display Question Number : Yes Single Line Question Option : No Option Orientation : Vertical

A transformer, fed from an alternator at 230 V, 50 Hz, has an eddy-current loss of 50 W and a hysteresis loss of 100 W. If the speed of the prime-mover driving the alternator drops to 80% of its previous speed, then eddy-current and hysteresis losses in the transformer would respectively be

Options :

1. ✖ 40 W, 80 W

2. ✔ 32 W, 80 W

3. ✖ 32 W, 64 W

4. ✖ 40 W, 64 W

Question Number : 111 Question Id : 5113468751 Question Type : MCQ Option Shuffling : Yes Display Question Number : Yes Single Line Question Option : No Option Orientation : Vertical

If a hybrid stepper motor has a rotor pitch of 36° and a step angle of 9°, the number of its phases must be

Options :

1. ✔ 4

2. ✖ 2

3. ✖ 3

4. ✖ 6

Question Number : 112 Question Id : 5113468752 Question Type : MCQ Option Shuffling : Yes Display Question Number : Yes Single Line Question Option : No Option Orientation : Vertical

An SCR has half cycle surge current rating of 3000 A for 50 Hz supply. One cycle surge current will be

Options :

1. ✖ 1500 A

2. ✖ 6000 A

3. ✔ 2121.32 A

4. ✖ 4242.64 A

Question Number : 113 Question Id : 5113468753 Question Type : MCQ Option Shuffling : Yes Display Question Number : Yes Single Line Question Option : No Option Orientation : Vertical

An SCR is considered to be a semi controlled device because

Options :

1. ✖ it can be turned OFF but not ON with a gate pulse.

2. ✖ it conducts only during one half cycle of an alternating current wave.

3. ✔ it can be turned ON but not OFF with a gate pulse.

4. ✖ it can be turned ON only during one half cycle of an AC.

Question Number : 114 Question Id : 5113468754 Question Type : MCQ Option Shuffling : Yes Display Question Number : Yes Single Line Question Option : No Option Orientation : Vertical

A single phase one pulse controlled circuit has a resistance R and counter emf E load 400 sin(314 t) as the source voltage. For a load counter emf of 200 V, the range of firing angle control is

Options :

1. ✔ 30° to 150°.

2. ✖ 30° to 180°.

3. ✖ 60° to 120°.

4. ✖ 60° to 180°.

Question Number : 115 Question Id : 5113468755 Question Type : MCQ Option Shuffling : Yes Display Question Number : Yes Single Line Question Option : No Option Orientation : Vertical

A single phase full bridge inverter can be operated in load commutation mode in case load consist of

Options :

1. ✖ RL.

2. ✔ RLC underdamped

3. ✖ RLC overdamped.

4. ✖ RLC critically damped.

Question Number : 116 Question Id : 5113468756 Question Type : MCQ Option Shuffling : Yes Display Question Number : Yes Single Line Question Option : No Option Orientation : Vertical

A step up chopper has input voltage of 110 V and output voltage of 150 V. The value of duty cycle is

Options :

1. ✖ 0.32

2. ✔ 0.67

3. ✖ 0.45

4. ✖ 0.27

Question Number : 117 Question Id : 5113468757 Question Type : MCQ Option Shuffling : Yes Display Question Number : Yes Single Line Question Option : No Option Orientation : Vertical

If holding current of a thyristor is 2 mA then latching current can be

Options :

1. ✖ 0.01A

2. ✖ 0.002A

3. ✖ 0.009A

4. ✔ 0.004A

Question Number : 118 Question Id : 5113468758 Question Type : MCQ Option Shuffling : Yes Display Question Number : Yes Single Line Question Option : No Option Orientation : Vertical

In reverse blocking mode of a thyristor

Options :

1. ✖ junction J_2 is in reverse bias and J_1, J_3 are in forward bias

2. ✖ junction J_3 is in forward bias and J_1, J_2 are in reverse bias.

3. ✔ junctions J_1, J_3 are in reverse bias and J_2 is in forward bias

4. ✖ junctions J_1, J_2 are in forward bias and J_3 is in reverse bias.

Question Number : 119 Question Id : 5113468759 Question Type : MCQ Option Shuffling : Yes Display Question Number : Yes Single Line Question Option : No Option Orientation : Vertical

For Thyristors, which type of triggering is the most reliable?

Options :

1. ✖ Forward voltage triggering

2. ✔ Gate triggering.

3. ✖ dV / dt triggering

4. ✖ Thermal triggering.

Question Number : 120 Question Id : 5113468760 Question Type : MCQ Option Shuffling : Yes Display Question Number : Yes Single Line Question Option : No Option Orientation : Vertical

Under normal operating condition voltage clamping device offers impedance of

Options :

1. ✔ high value

2. ✖ low value.

3. ✖ zero value

4. ✖ moderate value.