**WORK SHEET NO. 4** Date_____

Month_____

**Competency: Understanding Basic Concepts**

1.

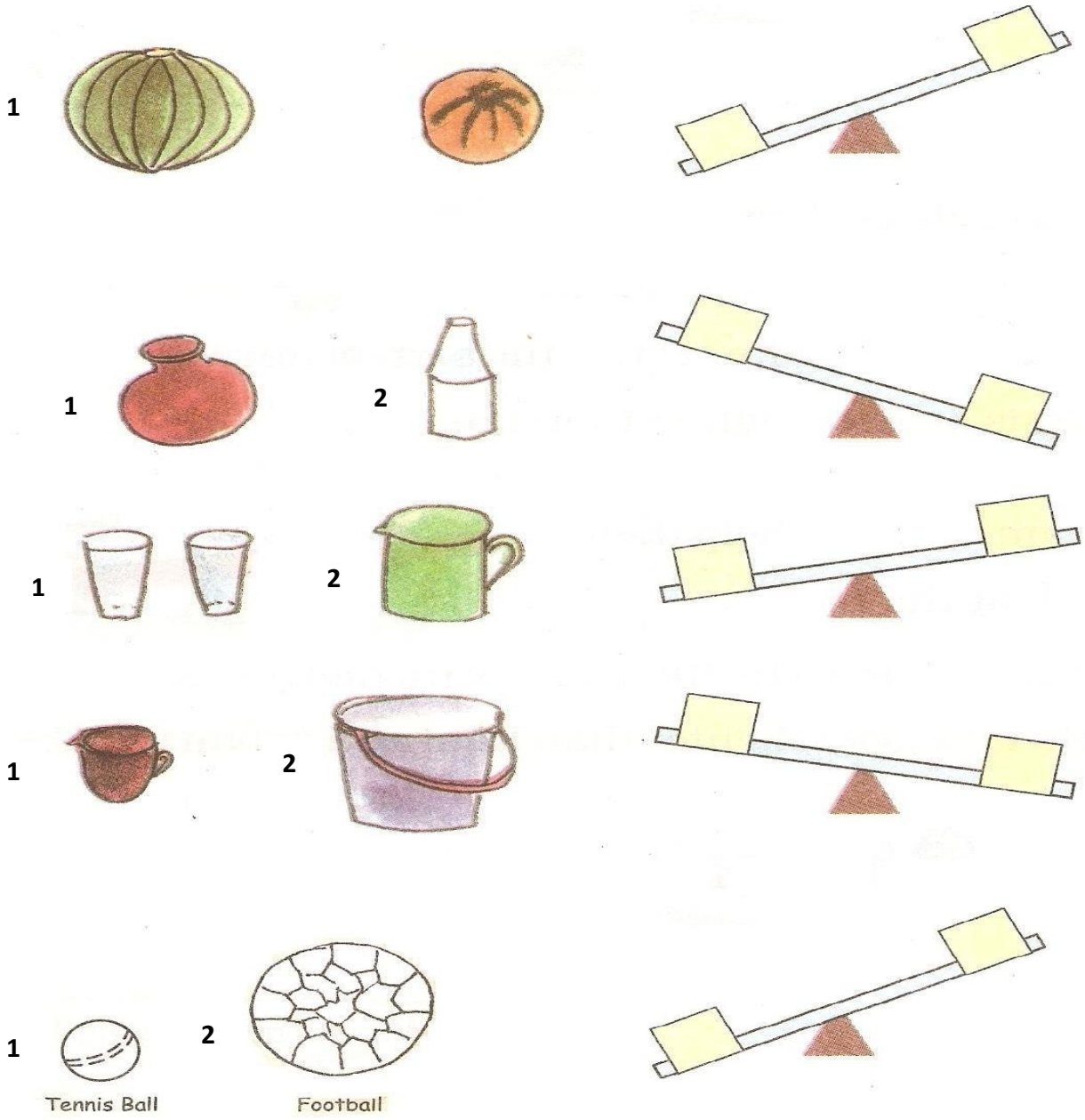

**Which of the things will make the see – saw go up and go down? Write the correct number in the box.**

**Teacher's signature** **Parent's signature**